Name _____

Total /9

Major 3rd and Minor 3rd Intervals

Can you identify the **major 3rd** and **minor 3rd** intervals. Circle your answers.

1.

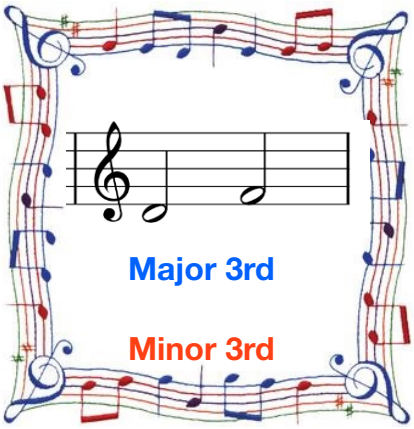

2.

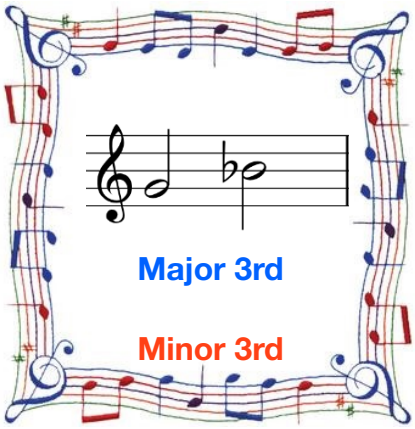

3.

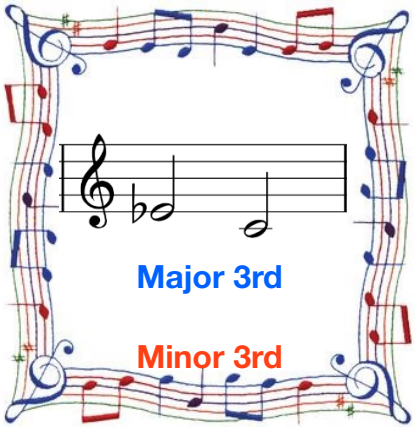

4.

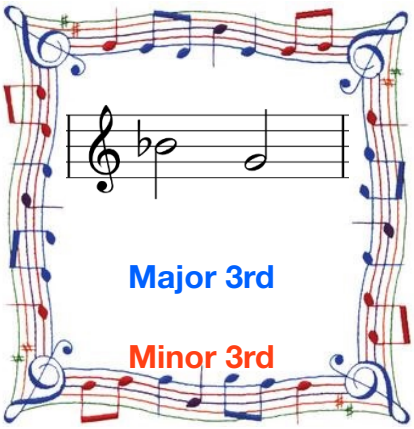

5.

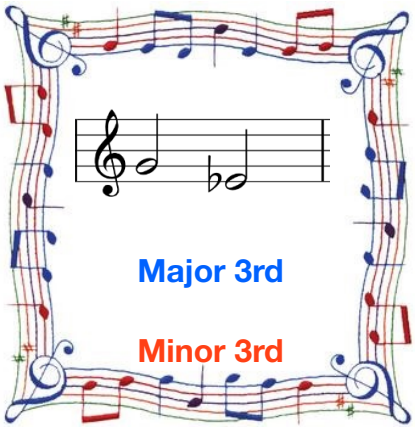

6.

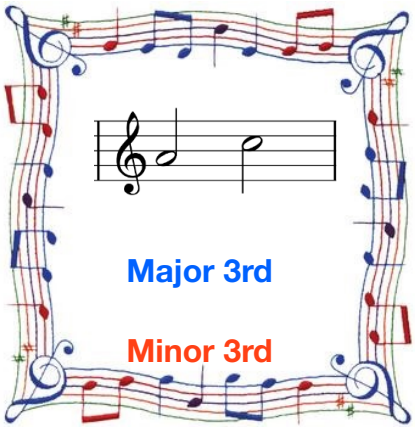

7.

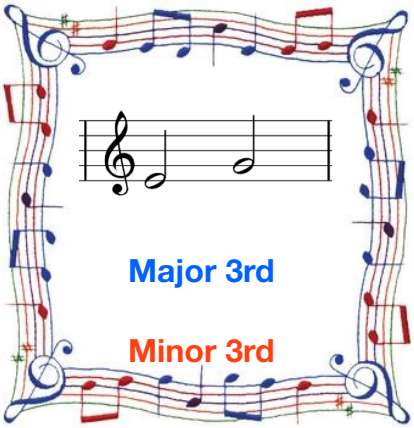

8.

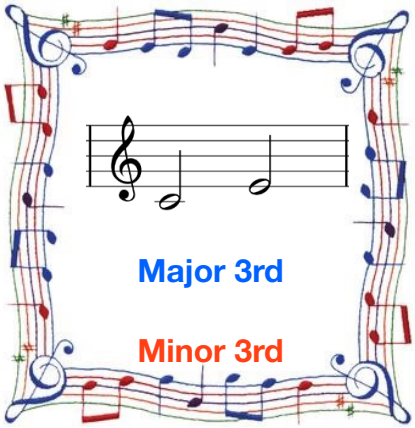

9.

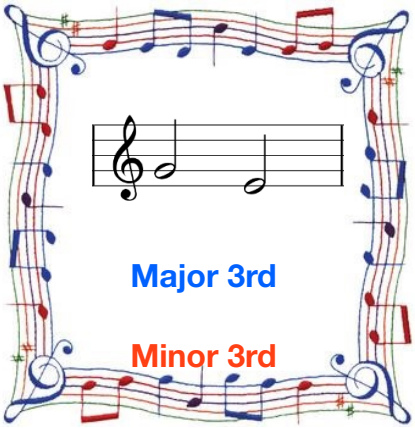